Name:_____

Fractions on a Number Line

1.

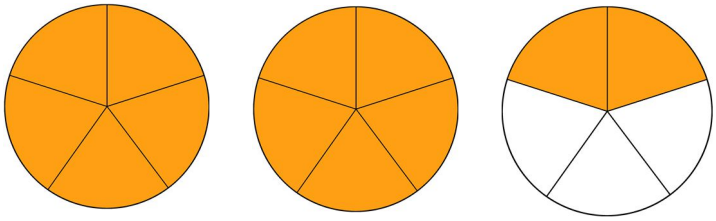

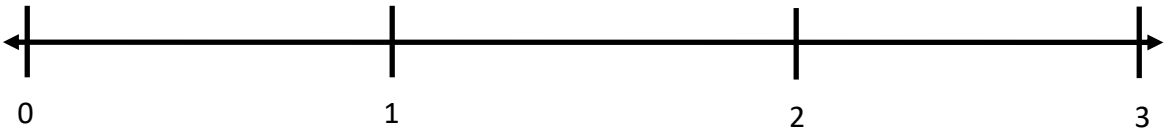

Plot a point on the number line to match the fraction shaded.

Fraction Shaded

_____

2.

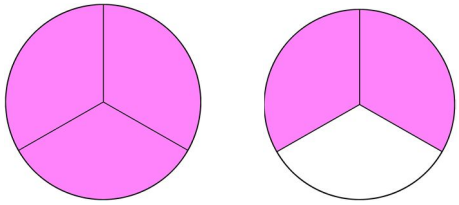

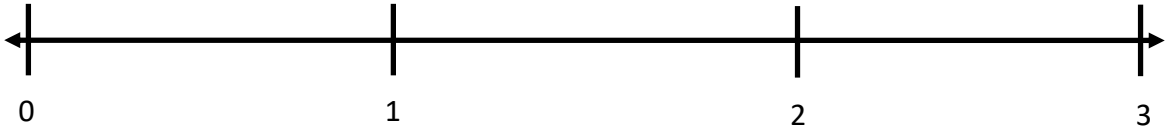

Plot a point on the number line to match the fraction shaded.

Fraction Shaded

_____

3.

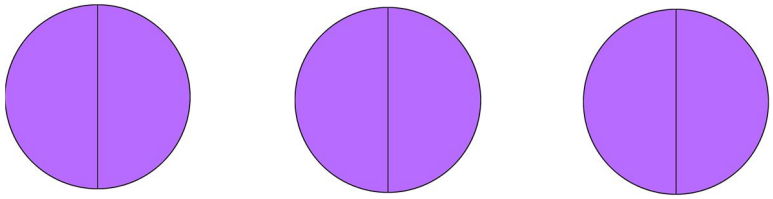

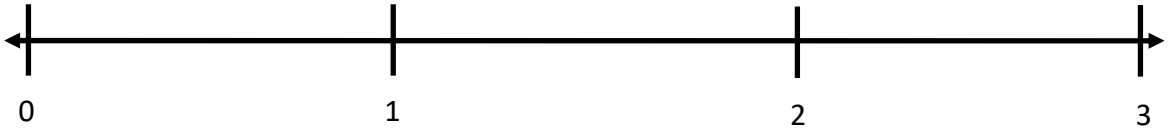

Plot a point on the number line to match the fraction shaded.

Fraction Shaded

_____

Clip art from A Little Peace of Africa by Laine Sutherland

© www.theteachersguide.com

Name:_____

Fractions on a Number Line

1.

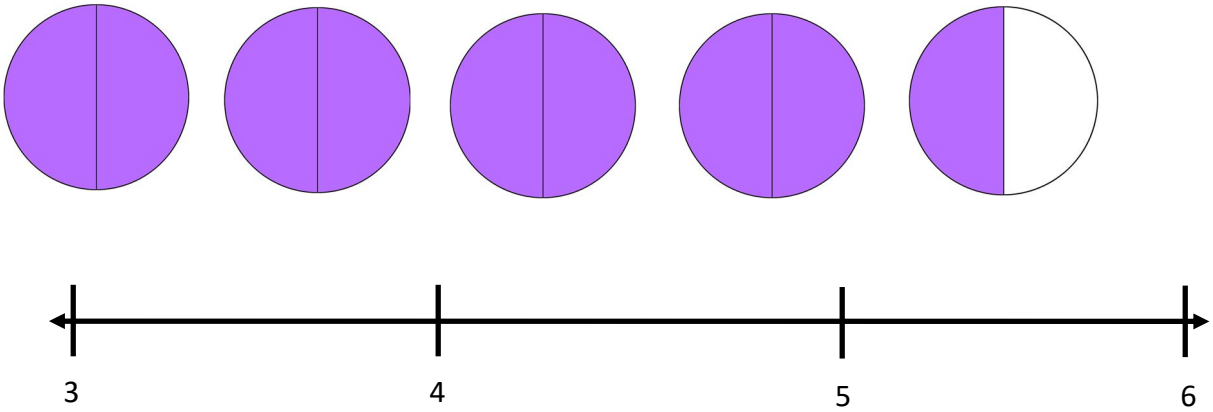

Plot a point on the number line to match the fraction shaded.

2.

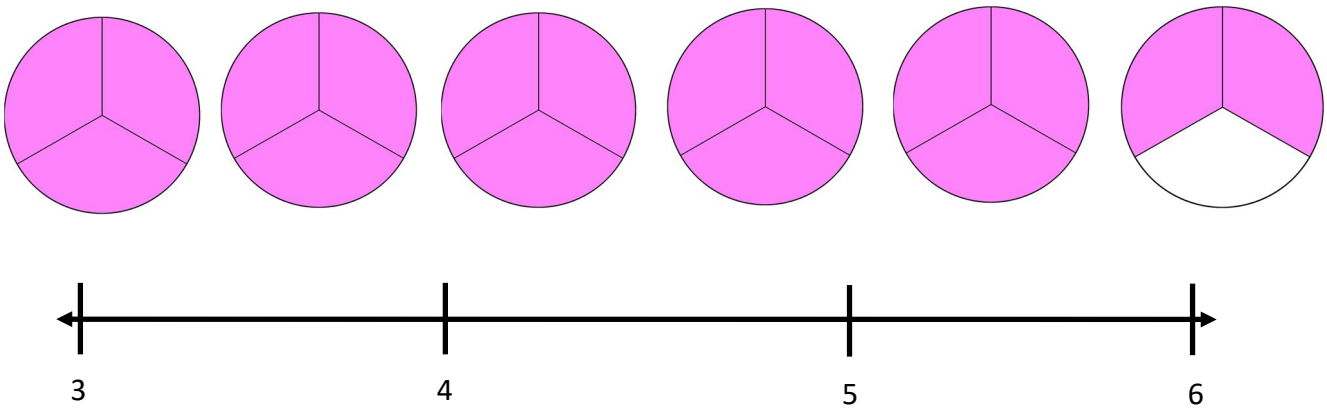

Plot a point on the number line to match the fraction shaded.

3.

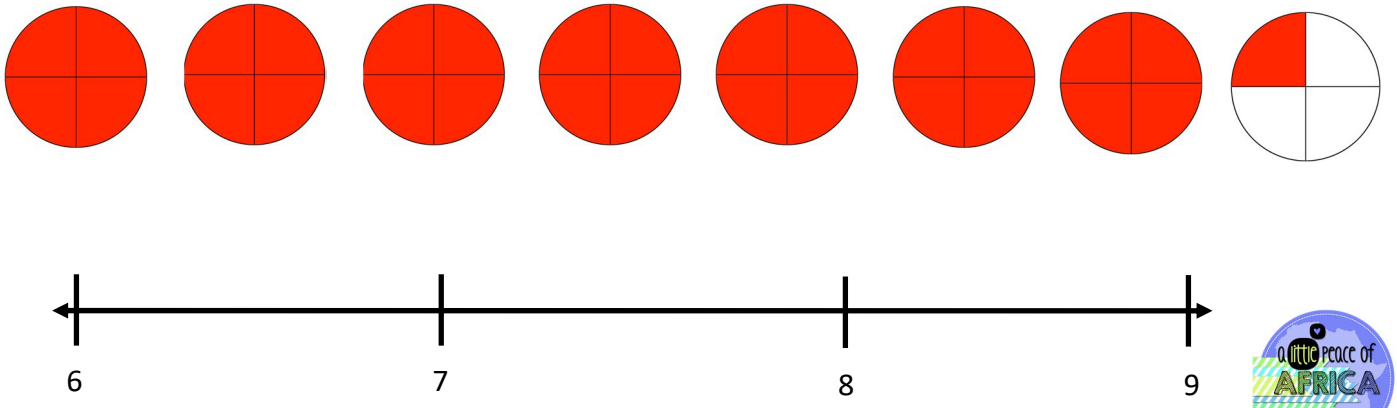

Plot a point on the number line to match the fraction shaded.

Clip art from A Little Peace of Africa by Laine Sutherland

http://www.teacherspayteachers.com/Store/A-Little-Peace-Of-Africa

© www.theteachersguide.com