Name_____

Use multiplication and division within 100 to solve .....

Division

Write the division number sentence shown by the array.

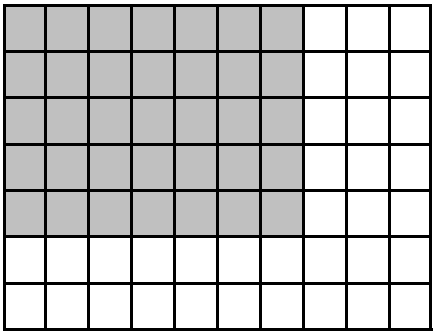

_____

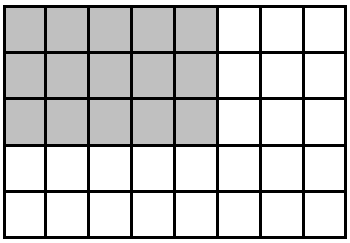

_____

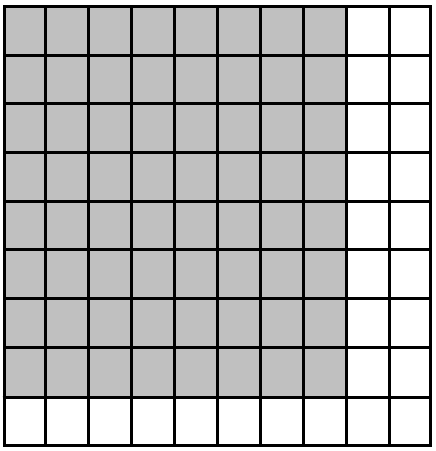

_____

© Downloaded freely from www.theteachersguide.com

Name_____

Use multiplication and division within 100 to solve .....

Division

Write the division number sentence shown by the array.

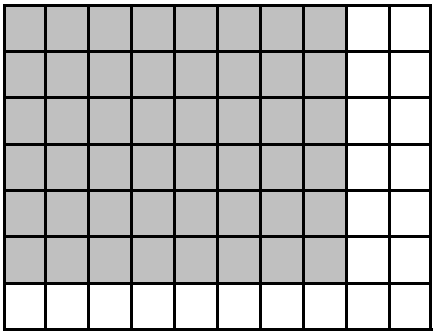

_____

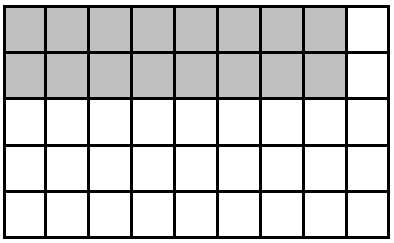

_____

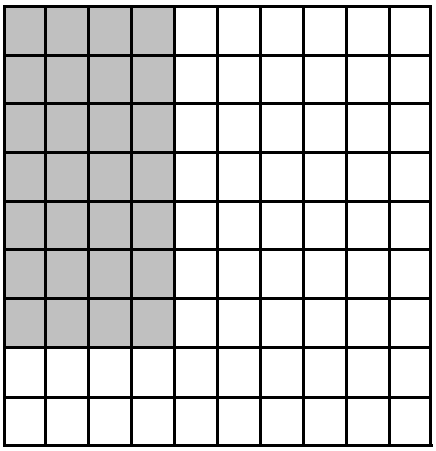

_____

© Downloaded freely from www.theteachersguide.com