Name:_____

Week 28 Day 1

Draw a shape with the correct number of sides to show the answer.

3 + 3 = ⬡

7 - 3 =

5 + 3 =

9 - 6 =

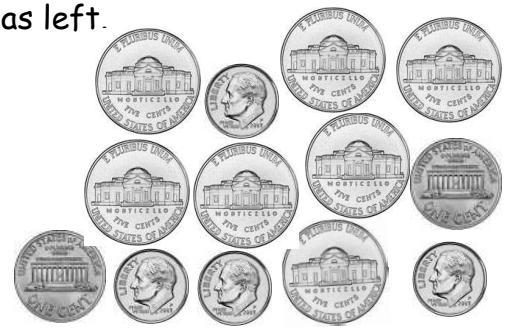

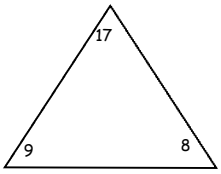

Bella has $4.45. She spends $3.78 on a doll. Mark out the extra coins to show how much money she has left.

Use the fact family to solve the problems.

___ + 8 = 17

___ - 8 = 9

9 + ___ = 17

17 - 8 + ___

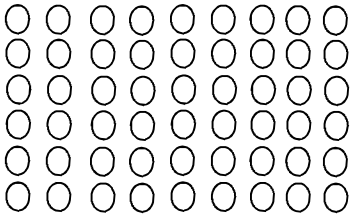

Write a repeated addition sentence to find the sum.

_____

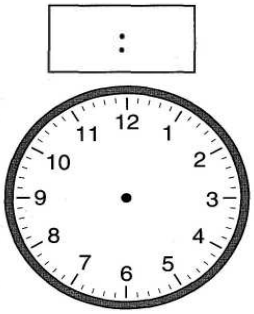

Show 12:45 on each clock.

Week 28 Day 2

Jada has 330 pennies. Write the number in expanded form. _____

She trades the pennies for dimes. Use tally marks to show how many dimes she has.

_____

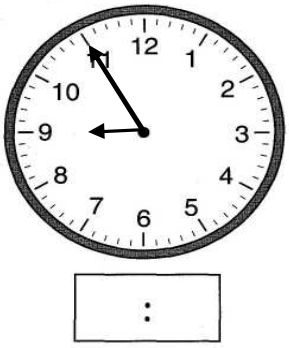

Avery says the clock shows 9:50. Explain why she is wrong and write the correct digital time.

Write a number in expanded form to make each one true.

300 + 40 + 2 > _____

100 + 3 > _____

400 + 40 + 8 < _____

300 + 40 + 0 = _____

Find the sums.

Use doubles, sums of tens, and near doubles grouping to help.

3 + 6 + 4 + 3 + 7 + 3 = ___

8 + 5 + 7 + 5 + 1 + 9 = ___

Name:_____

Week 28 Day 3

Solve and check with addition

950

- 584

+_____

Braiden needs $2.99 for a new football. He has the money below in his piggy bank. How much more money does he need?

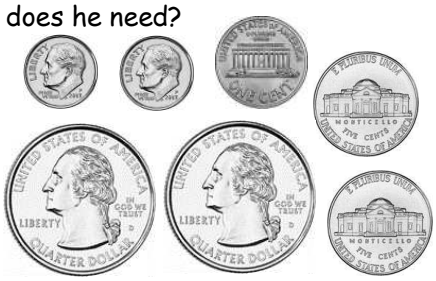

Partition (divide) the circle in 2 equal parts.

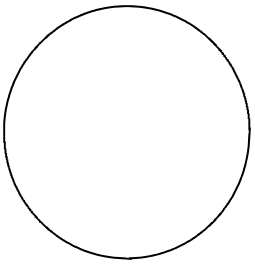

__ halves

Write the number in expanded and word form.

8457

Draw a shape with 5 angles.

How many sides does it have?

_____ sides

Week 28 Day 4

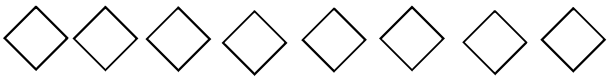

Write a repeated addition sentence to find the total number of sides.

_____

Finish the pattern.

285, 280, _____, _____, _____, _____,

_____, _____

Circle the 6th number in the pattern.. Write a doubles fact to equal the number you circled.

_____ + _____ = _____

Sunday	45 cups
Monday	15 cups
Tuesday	25 cups
Wednesday	25 cups
Thursday	30 cups
Friday	35 cups
Saturday	75 cups

Maya and Jada sold lemonade for 1 week during the summer. They recorded how many cups they sold per day on the table. Use the table to answer the questions.

1. How many cups of lemonade did they sell on the weekend? _____

2. On which day did they sell the least amount of lemonade? _____

3. How many more cups were sold on Saturday than on Monday?_____

Name:_____

Week 28 Day 5

What is the sum of 627, 75, and 58?

Put the money amounts in order from least to greatest.

$345 $3.45 $.34 $34

_____ _____ _____ _____

It is 3:45. Brooklyn has a game at 5:30. The game will last for 2 hours. What time will the game end?

Write the money amount two different ways.

fifty seven cents

_____ _____

three hundred thirty four cents

_____ _____

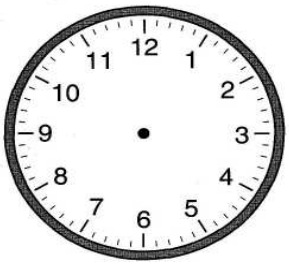

Show half past 6:50 on both clock

:

Week 28 WP

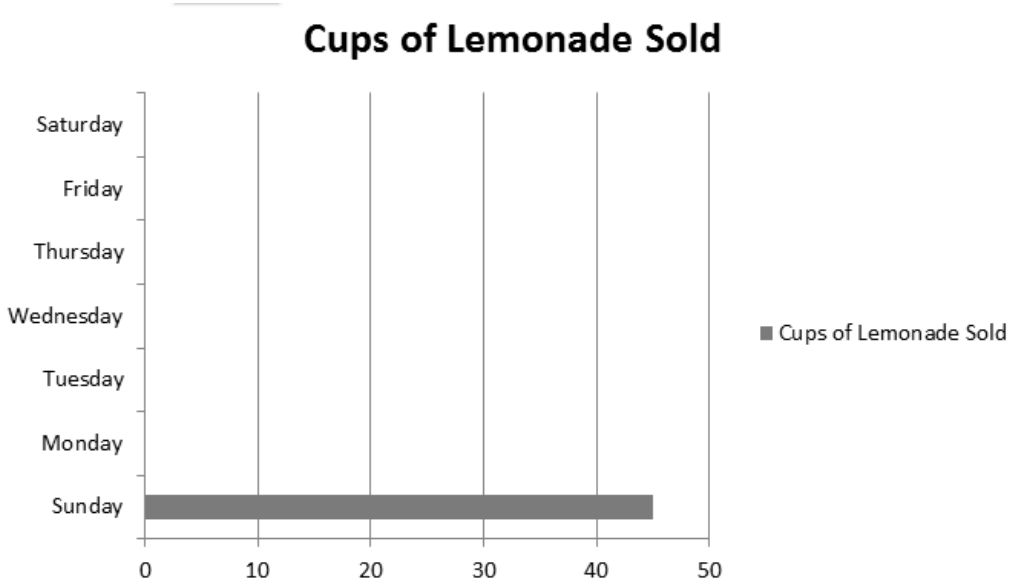

Complete the bar graph to match the table of lemonade sales.

Sunday	45 cups
Monday	15 cups
Tuesday	25 cups
Wednesday	25 cups
Thursday	30 cups
Friday	35 cups
Saturday	75 cups