Name:_____

Number of Sides Line Plot

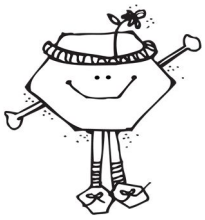

Look at each shape at the bottom of the page. Count the sides on each shape on place an **X** on the line plot. Circle each shape as you graph it.

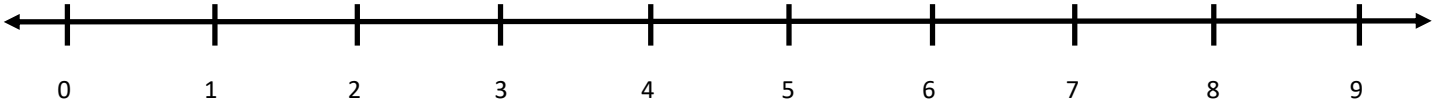

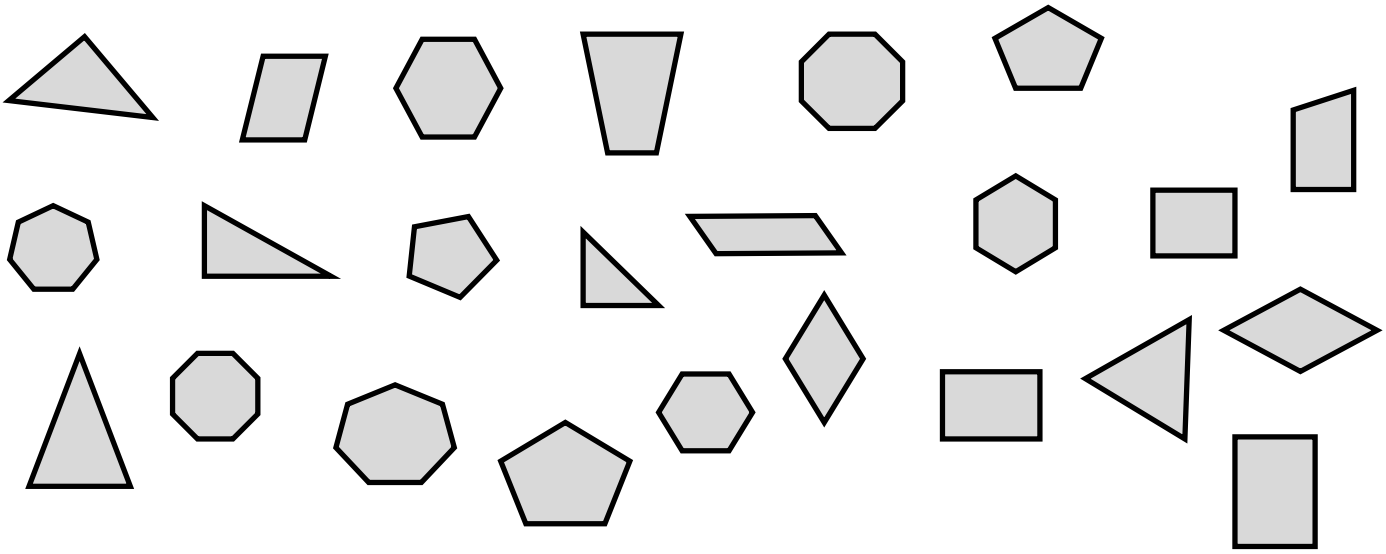

Graphics/fonts copyright DJ Inkers. www.djinkers.com

© www.theteachersguide.com

Name:_____

Number of Sides Line Plot

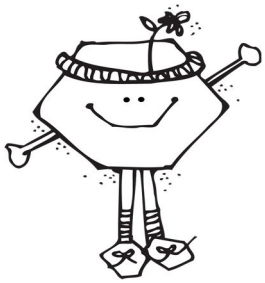

Use the line plot you created to answer the questions below.

1. Which number(s) of sides occurred most frequently? _____

2. How many 5 sided shapes did you place on the line plot? _____

3. How many shapes had at least 6 sides? _____

4. How many shapes had less than 6 sides? _____

5. How many shapes had an even number of sides? _____

6.

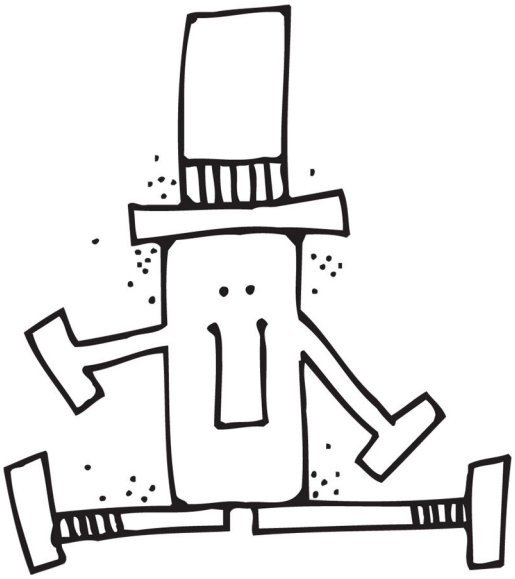

Graphics/fonts copyright DJ Inkers. www.djinkers.com

Which number(s) of sides occurred least frequently? _____

© www.theteachersguide.com