Name:_____

Ladybug Dots Line Plot

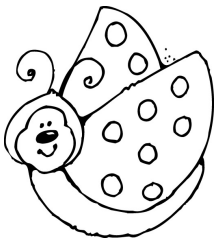

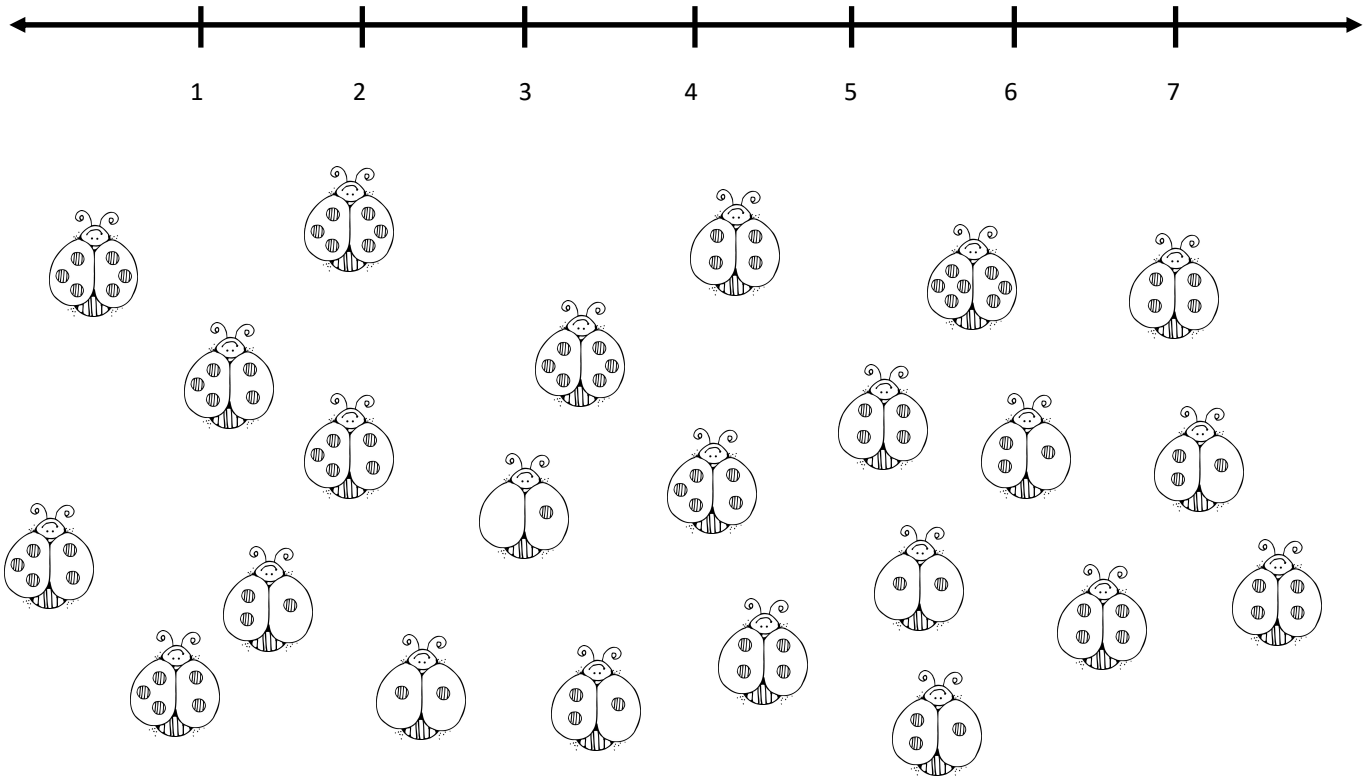

Color or mark off each ladybug as you plot the number of dots it has to complete the line plot.

USE THE DATA

1. What is the most frequent number(s) of dots? _____

2. What is the least frequent number(s) of dots? _____

3. How many ladybugs have at least 5 dots? _____

Graphics/fonts copyright DJ Inkers. www.djinkers.com

© www.theteachersguide.com