Name:_____

Week 6 Day 1

Complete the number sentence.

45
+34

27
+32

Use >, <, or = to compare the numbers.

846 ___ 245 425 ___ 85

105 ___ 150 468 ___ 468

What is 10 more than?

45 _____

58 _____

30 _____

Circle the greatest number

584 495 349

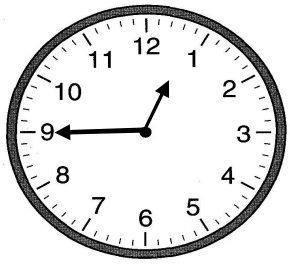

Write the time.

:

Week 6 Day 2

Add

5 + 4 + 6 = _____

3 + 4 + 3 = ____

Skip count by 10 starting with 48.

48, ____, ____, ____, ____

How many hundreds, tens and ones?

675

____ hundreds

____ tens

____ ones

Write the number in standard form.

200 + 60 + 7

_____

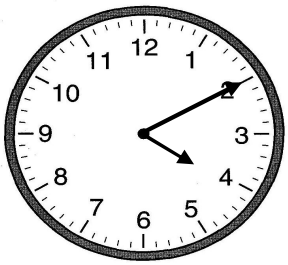

Write the time.

:

Name:_____

Week 6 Day 3

Complete the number sentence.

____ + 3 = 8 8 + ____ = 17

12 - ____ = 6 ____ + 8 = 12

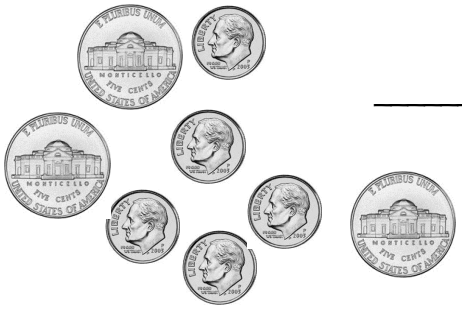

How much money?

_____

What is the biggest number you can make with the numbers below?

4 2 8

_____

Circle the group of numbers that are from least to greatest.

a) 45, 78, 24, 7

b) 7, 24, 45, 78

c) 7, 24, 78, 45

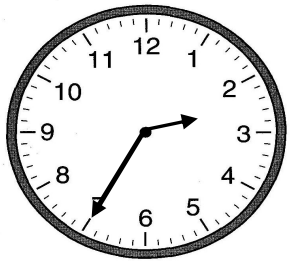

Write the time.

:

Week 6 Day 4

Complete the number sentence.

____ + 4 = 11 7 + ____ = 17

15 - ____ = 6 ____ - 8 = 3

Skip count by 5 starting with 25.

25, ____, ____, ____, ____, ____

How many hundreds, tens and ones?

497

____ hundreds

____ tens

____ ones

Write the number in standard form.

400 + 7

_____

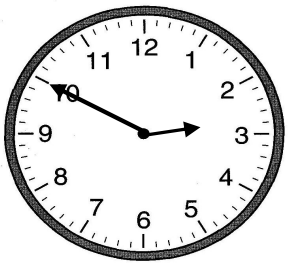

Write the time.

:

Name:_____

Week 6 Day 5

Complete the number sentence.

____ + 7 = 18 5 + ____ = 13

15 - ____ = 10 ____ - 6 = 7

Write the numbers in order from least to greatest.

84, 56, 98, 23

_____ , _____, _____ , _____

Write the value of the underlined digit.

9<u>4</u>5 _____

<u>9</u>45 _____

94<u>5</u> _____

Circle the group of numbers that are from least to greatest.

a) 23, 12, 65, 78

b) 78, 65, 23, 12

c) 12, 23, 65, 78

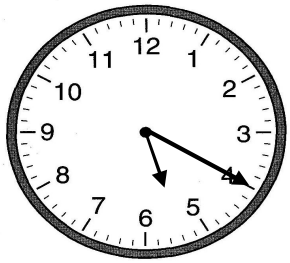

Write the time.

:

Week 6 WP

Caleb has 32 pennies. Hunter has 24 pennies. Conner has 21 pennies. How many pennies do they have altogether?