Name:_____

Week 22 Day 1

Complete the number sentence.

426 + 348 =

400 + 20 + 6 + 300 + 40 + 8 =

400 + ___ + 20 + ___ + 6 + __ =

700 + 60 + 14 =

700 + 60 + 10 + 4 =

700 + 70 + 4 = ___

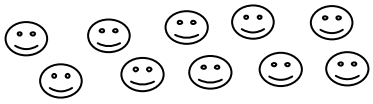

Circle pairs to determine if the number is even or odd.
Write an addition fact to show your answer.

even / odd

What is 100 more than?

486 _____

7582 _____

726 _____

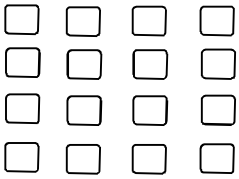

Use repeated addition to show the number of objects in the array.

_____

What time is it on the clock below if the sun is up?

Circle a.m. or p.m.

:

a.m. p.m.

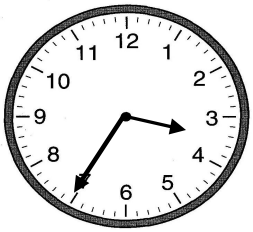

Week 22 Day 2

Add or subtract.

$$\begin{array}{r} 962 \\ -\ 425 \\ \hline \end{array} \qquad \begin{array}{r} 846 \\ +\ 426 \\ \hline \end{array}$$

Dakota is counting by tens. Circle the spot where he messed up and correct it below.

370, 380, 390, 300, 310, 320

370, ___, ___, ___, ___, ___

Write >, <, or = to compare the numbers.

482 + 100 ___ 488 - 10

365 + 200 ___ 759 - 200

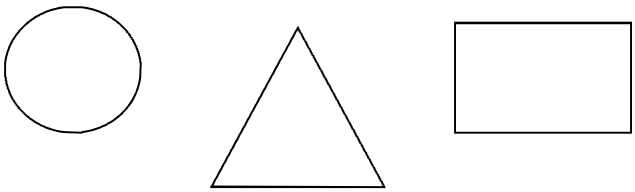

Draw lines to divide the shapes into halves.

Name:_____

Week 22 Day 3

Complete the number sentence.

68 - a = 62 b + 10 = 56

a = b = ____

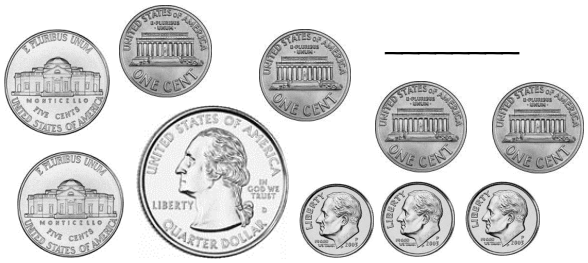

How much money?

_____

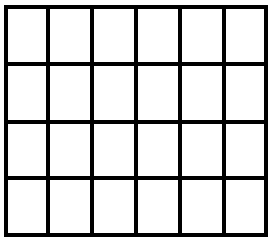

Shade in boxes to match the repeated addition below.

5 + 5 + 5 = 15

Write the number in standard form.

700 + 20 + 3

_____

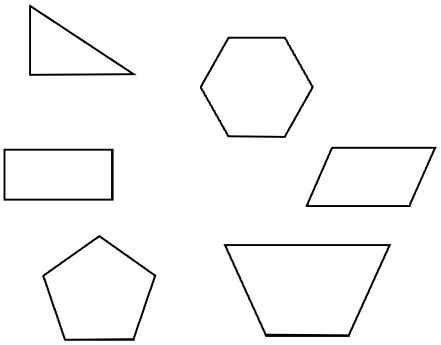

Circle the quadrilaterals.

Week 22 Day 4

Estimate the width of a clipboard.

3 inches

10 inches

2 feet

1 yard

Finish the pattern.

555, 560, 565, _____, _____, _____, _____

_____, _____, _____,_____,_____, _____

Chace measured the length of his desk with paper clips and with crayons. His desk was 15 paper clips long. His desk was 6 crayons long. Why did he get different answers with each measurement unit?

_____

_____

_____

Name:_____

Week 22 Day 5

Complete the problems.

25	65
49	15
+ 24	+ 45

Write the numbers in order from least to greatest.

500 + 40 + 2

200 + 60 + 9

800 + 6

_____ , _____, _____

Write the value of the underlined digit.

4<u>2</u>9 _____

39<u>7</u> _____

<u>4</u>85 _____

Write the number in word form.

7595

_____

_____

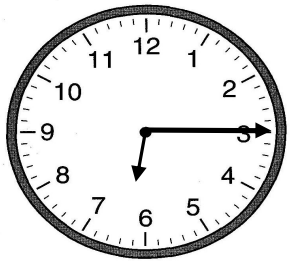

Write the time.

:

Week 22 WP

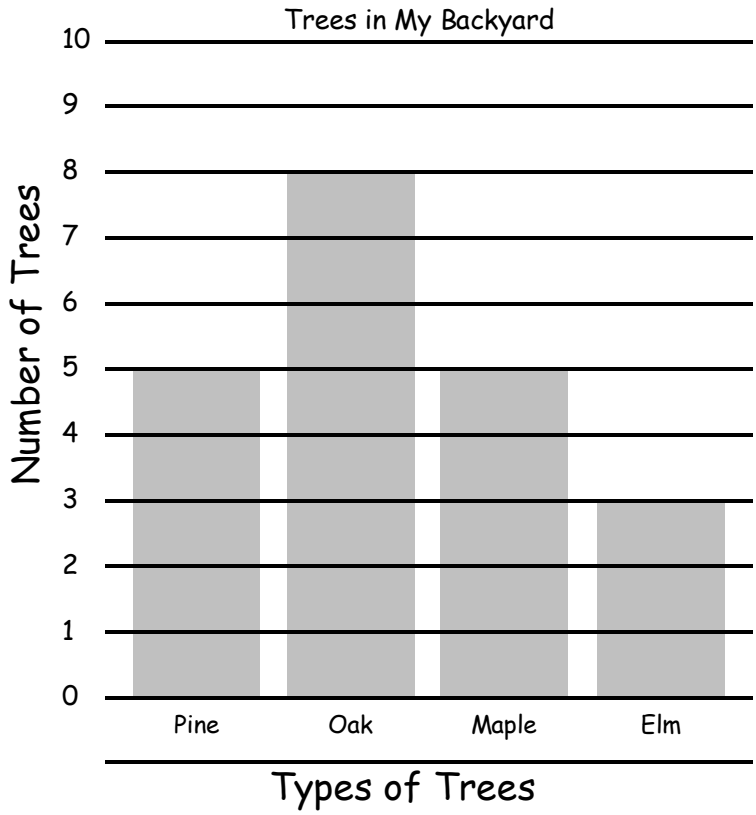

1. How many oak trees are in the yard?

_____

2. How many more pine trees than elm trees are in the yard?

_____

3. How many trees are in the yard altogether?

_____