Name:_____

Week 19 Day 1

Complete the number sentence.

36 + 42 =

30 + ____ + 6 + ____ =

_____ + _____ = ____

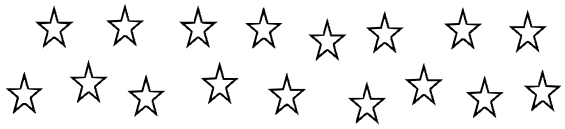

Circle pairs of stars to find out if there is an even or odd amount.

even / odd

What is 100 more than?

485 _____

35 _____

367 _____

Write a fact family using.....

6 9 15

__ + __ = __

__ + __ = __

__ - __ = __

__ - __ = __

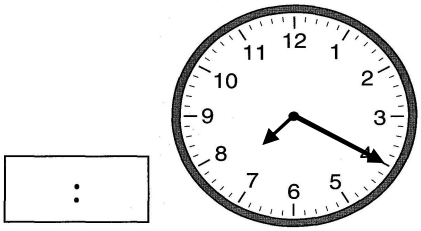

What time will it be two hours after the time shown?

Week 19 Day 2

Add or subtract.

$$\begin{array}{r} 574 \\ -\ 275 \\ \hline \end{array} \qquad \begin{array}{r} 764 \\ +\ 547 \\ \hline \end{array}$$

Chace had $2.47. His mom gave him 4 dollars. How much money does Chace have now? Skip count to find the answer.

_____, _____, _____, _____, _____,

_____

Write >, <, or = to compare the numbers.

435 + 100 ____ 644 - 100

78 + 100 ____ 267 - 100

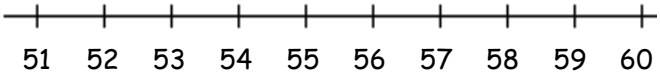

Finish the number line Use the number line to solve.

53 + 6 = _____

Name:_____

Week 19 Day 3

Complete the number sentence.

235 - a = 225 b + 100 = 357

a = b = ____

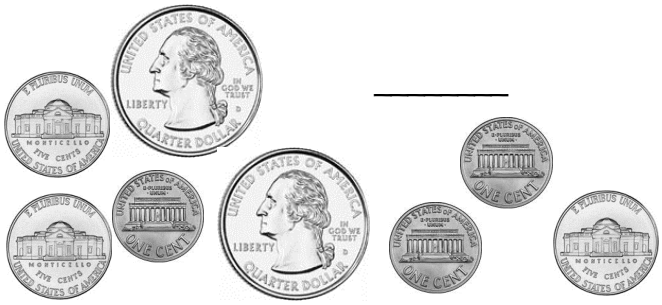

How much money?

_____

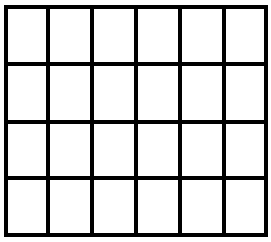

Shade in boxes to match the repeated addition below.

2 + 2 + 2 = 6

Write the number in standard form.

8000 + 400 + 20 + 5

_____

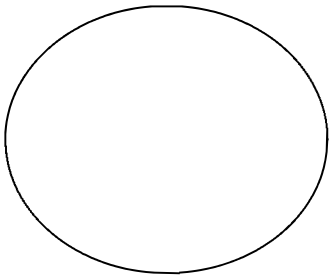

Divide the shape into halves.

Week 19 Day 4

Which tool would you use to measure the width of your desk?

ruler

yardstick

measuring tape

Finish the pattern.

735, 740, 745, _____, _____, _____, _____

Complete the line plot as your teacher instructs. (measure multiple objects)

1 2 3 4 5 6 7 8 9 10

Name:_____

Week 19 Day 5

Complete the problems.

25	42
45	20
+ 75	+ 28

Write the numbers in order from least to greatest.

45, 495, 38, 5459

_____ , _____, _____ , _____

Write the value of the underlined digit.

2<u>5</u>4 _____

644<u>8</u> _____

55<u>6</u> _____

Write the number in word form.

675

_____

_____

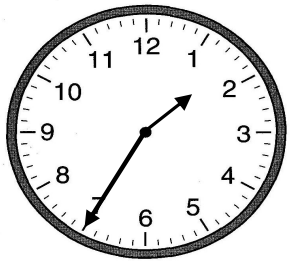

Write the time.

:

Week 19 WP

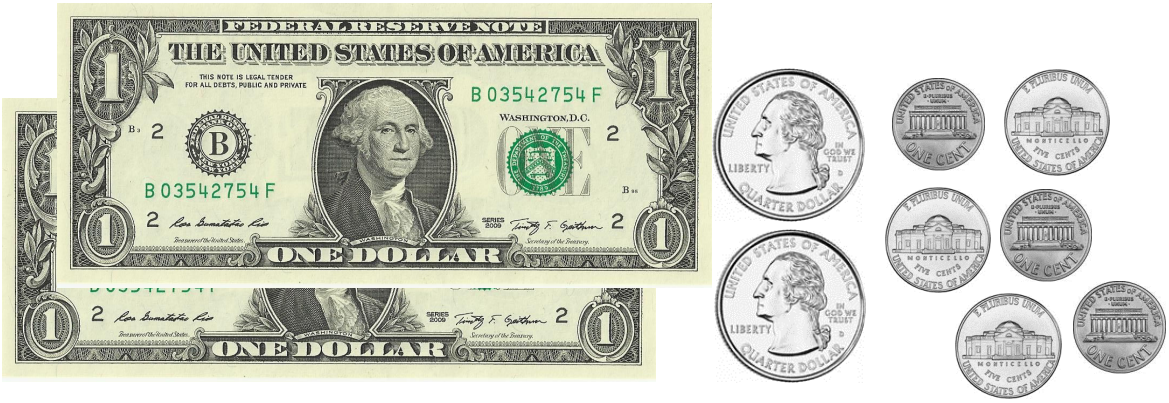

Jada had the money below in her purse. She bought a bag of chips for 49 cents. How much money does she have left? Show your work.