Name:_____

Week 16 Day 1

Complete the number sentence.

34 + 42 =

30 + 40 + 4 + 2 =

70 + 6 = ____

Is 17 even or odd? Draw pairs above and below the line. Show the number as a doubles or doubles plus one.

_____

even / odd ____ + ____ = 17

What is 20 less than?

68 _____

476 _____

234 _____

Write a fact family using.....

8 9 17

__ + __ = __

__ + __ = __

__ - __ = __

__ - __ = __

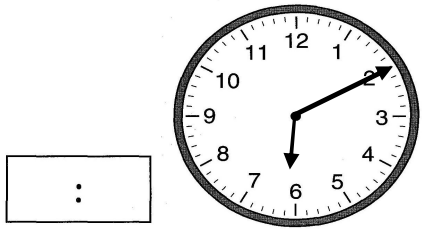

What time will it be one hour after the time shown?

Week 16 Day 2

Subtract.

835	672
- 68	- 24

Callie has 35 cents. She earned 6 more nickels for cleaning her room. How much money does Callie have now? Skip count to find the answer.

____, ____, ____, ____, ____, ____, ____

_____

Write >, <, or = to compare the numbers.

8 + 8 + 3 ____ 16 - 9

18 - 2 ____ 3 + 4 + 3

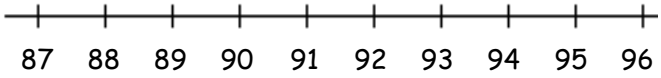

Use the number line to solve.

95 - 7 = = _____

Name:_____

Week 16 Day 3

Complete the number sentence.

13 - a = 6 b + 3 = 9

a = b = ____

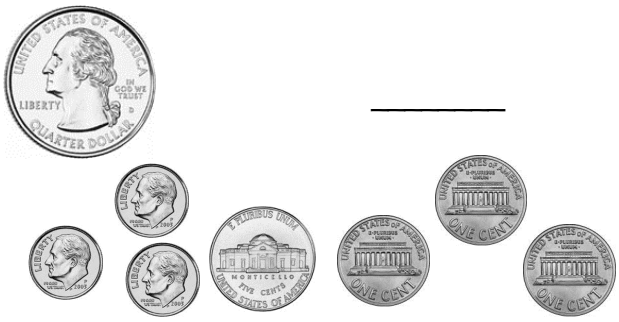

How much money?

_____

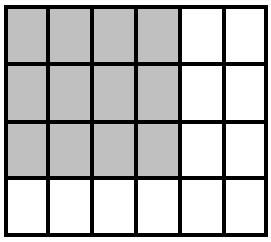

Use repeated addition to show how many boxes are shaded.

___ + ___ + ___ = ____

Write the number in standard form from least to greatest.

200 + 50 + 3

700 + 7

400 + 60 + 9

900 + 40 + 2

____, ____, ____, ____

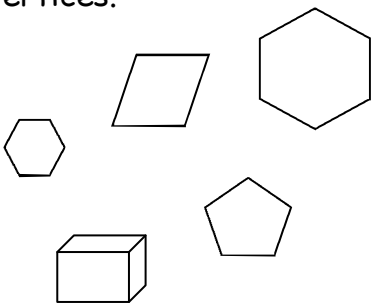

Circle the shapes with 6 vertices.

Week 16 Day 4

Estimate the width of this paper.

29 inches

9 inches

3 feet

Pakey has 437 cents in his piggy bank. Jesse has 20 cents more than Pakey. Owen has 20 cents more than Jesse. How much money does Jesse and Owen have?

Jesse has _____ cents.

Owen has _____ cents

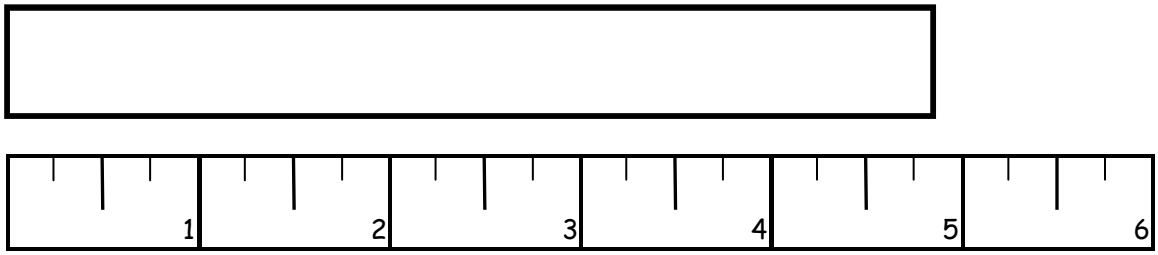

About how many inches wide is the rectangle? _____

Name:_____

Week 16 Day 5

Complete the number problems.

58	80	486
+ 39	- 42	+ 647

Braelynn has 45 cents. Kelsey has 33 cents. Braelynn wants to know how much more money she has then Kelsey. Did she solve it correctly? Why or why not?

45
+ 33
78

_____

_____

_____

_____

How many ones, tens, hundreds, and thousands.

6482

___ ones
___ tens
___ hundreds
___ thousands

Write the number in word form.

367

_____

_____

Finish the pattern.

___, ___, 495, 500,

___, ___, ___, ___

Week 16 WP

Brenna had 35 cents in her pocket. She bought a piece of gum for 10 cents. She earned 45 more cents for folding the laundry. How much money does Brenna have now?