Name:_____

Week 12 Day 1

Complete the number sentence.

547	335
+ 232	+ 453

Is 14 even or odd? Draw pairs above and below the line. Show the number as a doubles or doubles plus one.

_____

even / odd ___ + ___ = 14

What is 10 less than?

354 _____

755 _____

949 _____

Write a fact family using.....

9 8 17

___ + ___ = ___

___ + ___ = ___

___ - ___ = ___

___ - ___ = ___

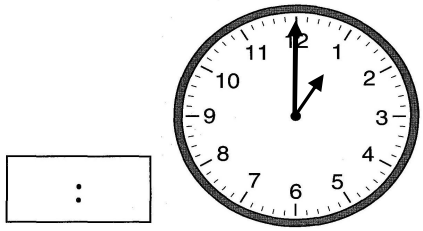

What time will it be one hour after the time shown?

Week 12 Day 2

Subtract.

54	89
- 34	- 83

Skip count by 100 starting with 95.

95, ____, ____, ____, ____

Write >, <, or = to compare the numbers.

800 + 70 + 4 ____ 800 + 70 + 9

100 + 30 + 3 ____ 300 + 7

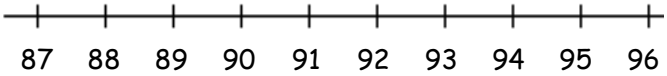

Use the number line to solve.

96 - 9 = = _____

Name:_____

Week 12 Day 3

Complete the number sentence.

5 + ____ = 9

5 + ? = 9

? = ____

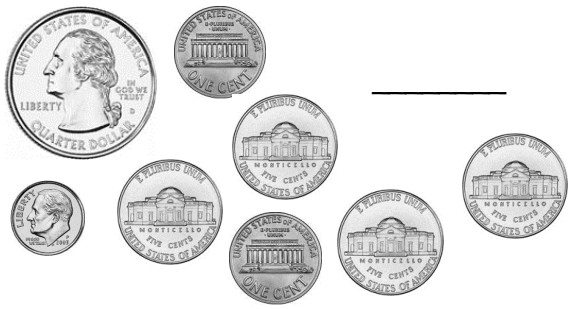

How much money?

_____

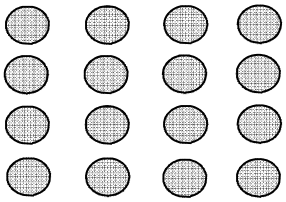

use repeated addition to show how many circles there are.

___ + ___ + ___ + ___ = ____

Put the numbers in order from least to greatest.

56, 459, 450, 324

____, ____, ____, ____

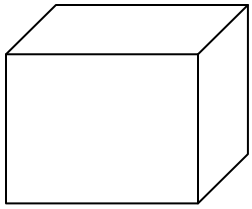

How many faces and vertices?

_____ sides _____ vertices

Week 12 Day 4

What would you use to measure a pencil? Circle one.

ruler

yardstick

measuring tape

What is 10 more than.....?

368 ____ 87 ____ 495 ____

What is 100 more than.....?

248 ____ 895 ____ 369 ____

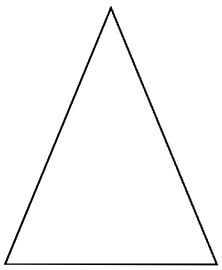

Partition (divide) the shape into 2 equal parts.

Write the number in expanded form.

482

_____

Draw a shape with 4 vertices.

Name:_____

Week 12 Day 5

Complete the number sentence.

54	83
- 42	- 30

Write the number.

five hundred sixty three

_____

How many ones, tens, and hundreds.

618

___ ones
___ tens
___ hundreds

Write the number in word form.

918

_____

_____

Finish the pattern.

10, 15, 20, ___, ___, ___

___, ___, ____, ___

Week 12 WP

Jaya had 22 pennies. She spent 11 pennies at the store. She earned 47 pennies for doing her chores. How many pennies does she have now? Show your work.