Name:_____

Area

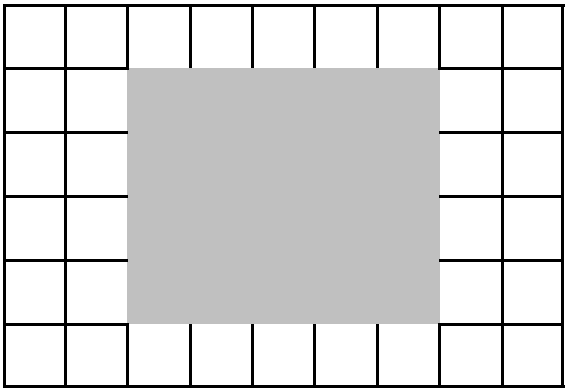

Directions: Find the are of the shaded shape. Use the square units around the shaded portion to figure out the number of rows and columns.

Area of shaded portion = _____ square units

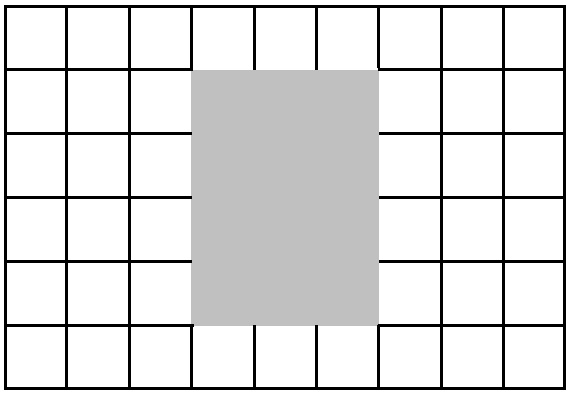

Area of shaded portion = _____ square units

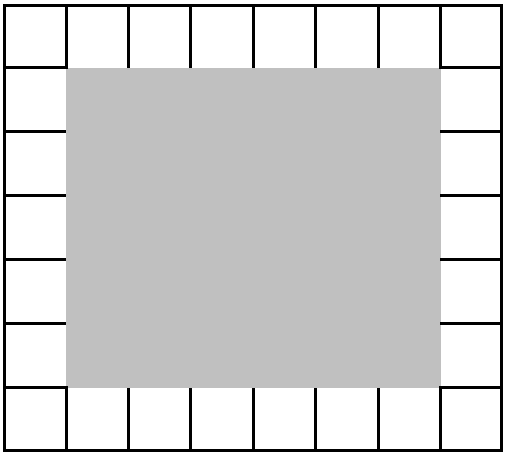

Area of shaded portion = _____ square units

Clip art/fonts used with permission from DJ Inkers djinkers.com

© www.theteachersguide.com

Name:_____

Area

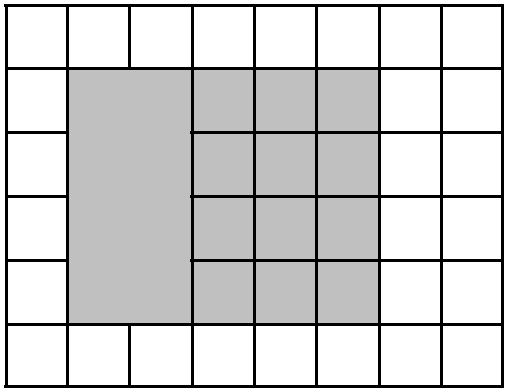

Directions: Find the are of the shaded shape. Use the square units around the shaded portion to figure out the number of rows and columns.

Area of shaded portion = _____ square units

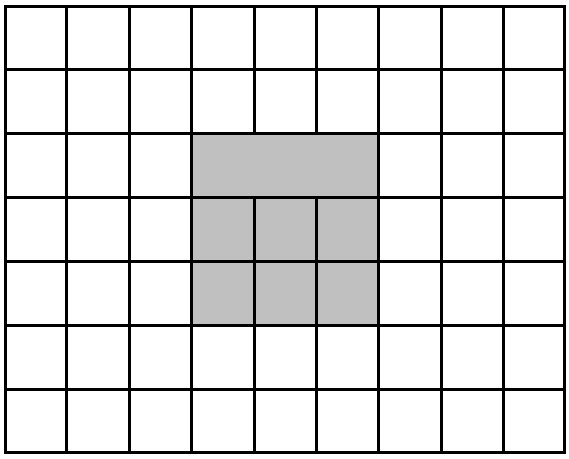

Area of shaded portion = _____ square units

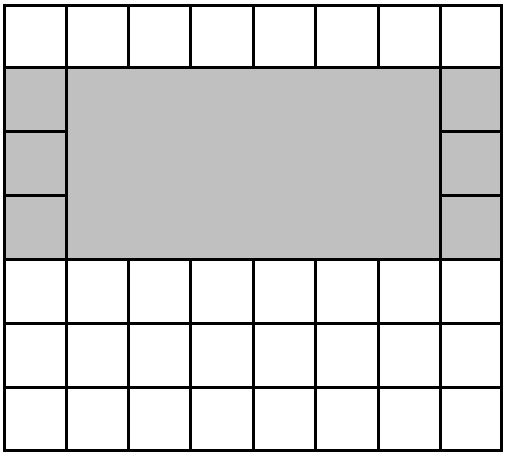

Area of shaded portion = _____ square units

Clip art/fonts used with permission from DJ Inkers djinkers.com

© www.theteachersguide.com