Name:_____

Area

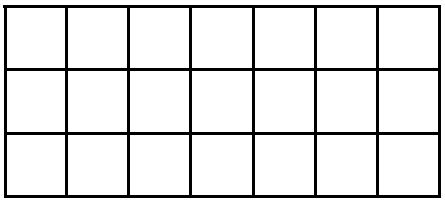

Directions: Fill in the number of rows and columns. Multiply the number of rows by the number of columns to find the area in square units.

___ columns

___ rows

Area = ___ rows **X** ___ columns

Area = _____square units

Area = ___ rows **X** ___ columns

Area = _____square units

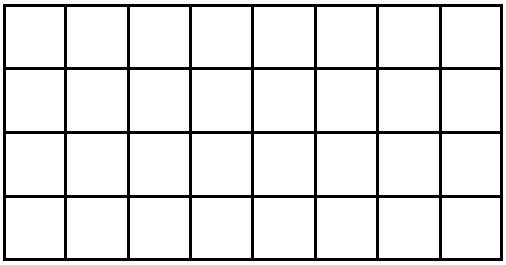

___ columns

___ rows

Area = ___ rows **X** ___ columns

Area = _____square units

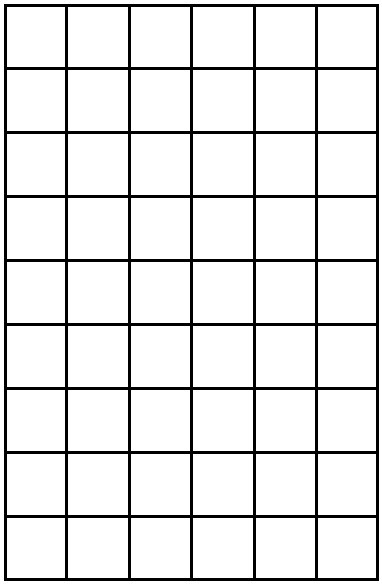

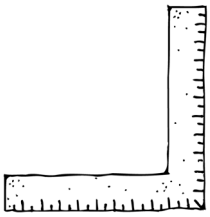

___ columns

___ rows

Clip art/fonts used with permission from DJ Inkers djinkers.com

© www.theteachersguide.com

Name:_____

Area

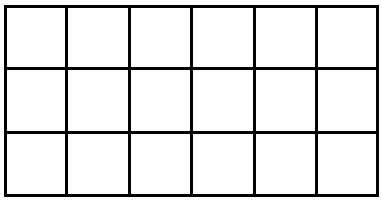

Directions: Fill in the number of rows and columns. Multiply the number of columns to find the area in square units.

___ columns

___ rows

Area = ___ rows **X** ___ columns

Area = _____square units

Area = ___ rows **X** ___ columns

Area = _____square units

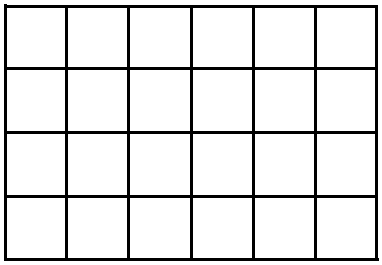

___ columns

___ rows

Area = ___ rows **X** ___ columns

Area = _____square units

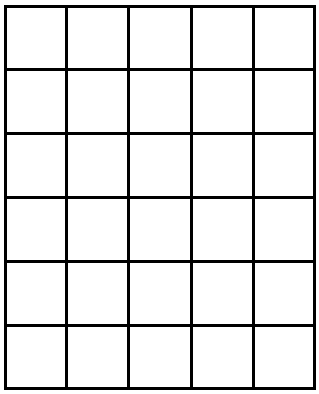

___ columns

___ rows

Clip art/fonts used with permission from DJ Inkers djinkers.com

© www.theteachersguide.com