Name:_____

Area

Directions: Count the squares to find the area of each rectangle. Label the number of rows and columns in the boxes

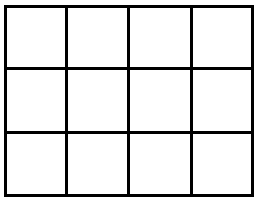

___ columns

___ rows

Area = _____ square units

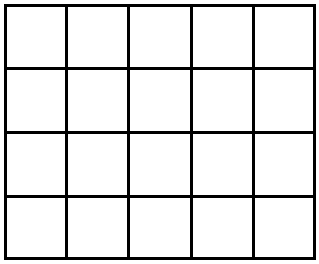

___ columns

___ rows

Area = _____ square units

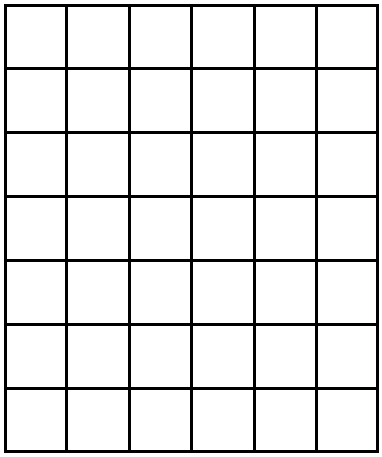

___ columns

___ rows

Area = _____ square units

Clip art/fonts used with permission from DJ Inkers djinkers.com

© www.theteachersguide.com

Name:_____

Area

Directions: Count the squares to find the area of each rectangle. Label the number of rows and columns in the boxes

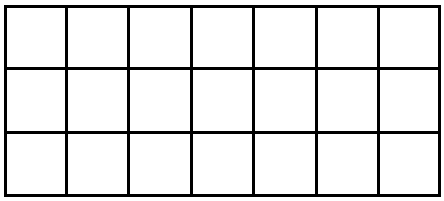

___ columns

___ rows

Area = _____ square units

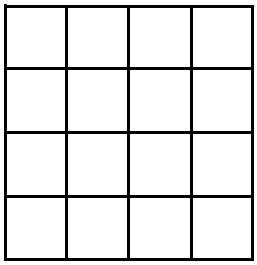

___ columns

Area = _____ square units

___ rows

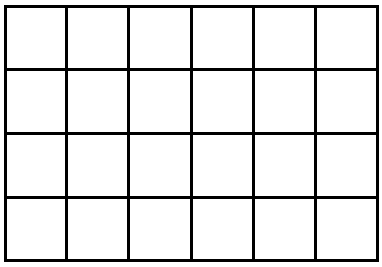

___ columns

Area = _____ square units

___ rows

Clip art/fonts used with permission from DJ Inkers djinkers.com

© www.theteachersguide.com